ZNAK WIĘKSZOŚCI, MNIEJSZOŚCI I RÓWNOŚCI

- odp. do zad. 6 -

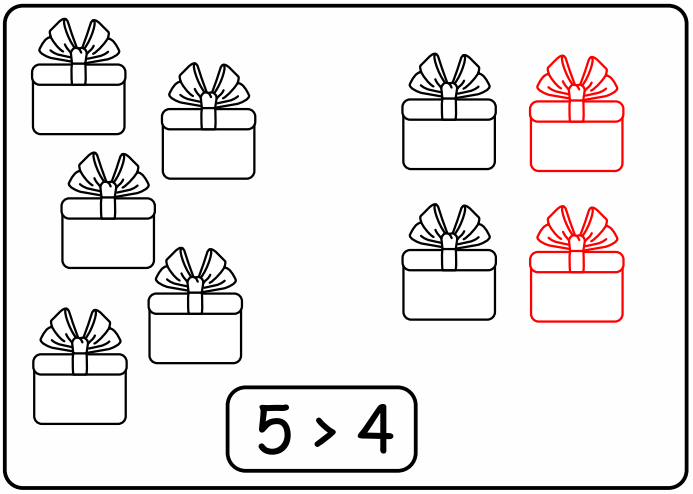

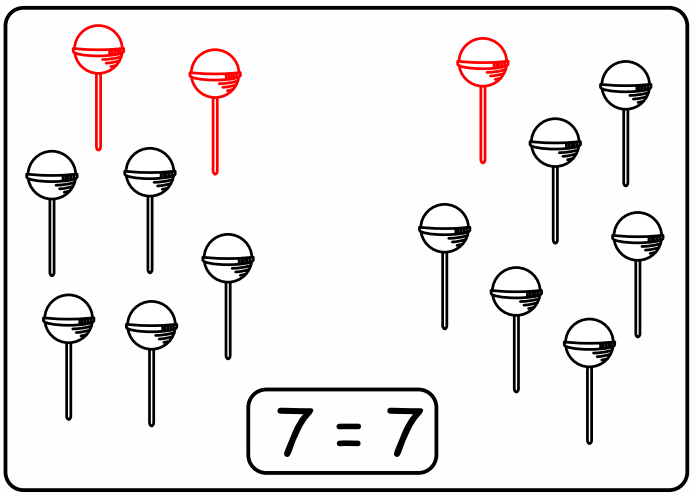

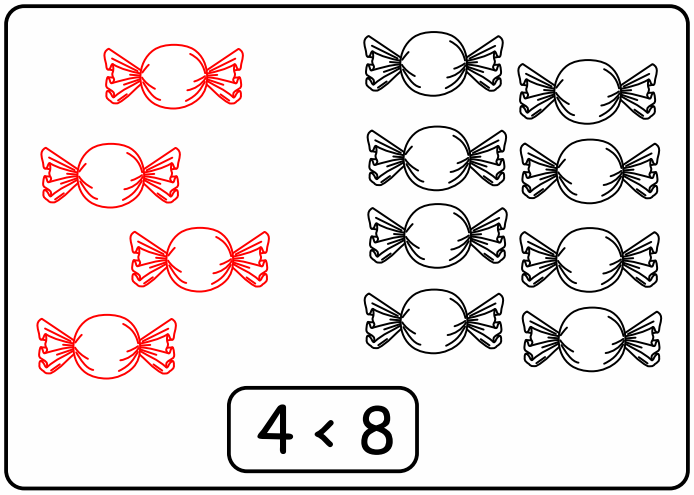

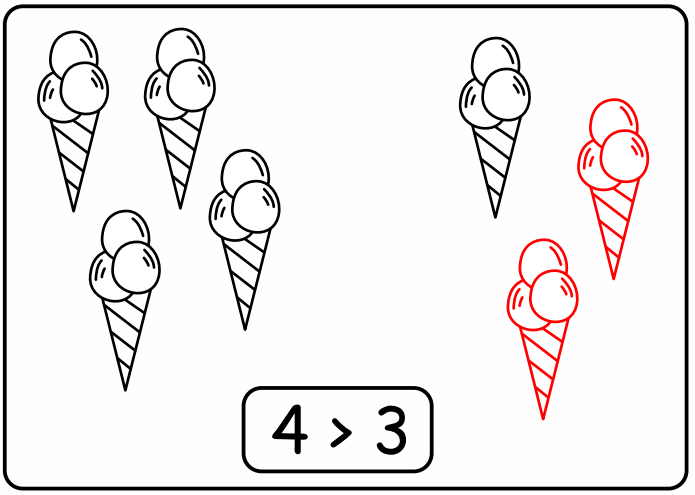

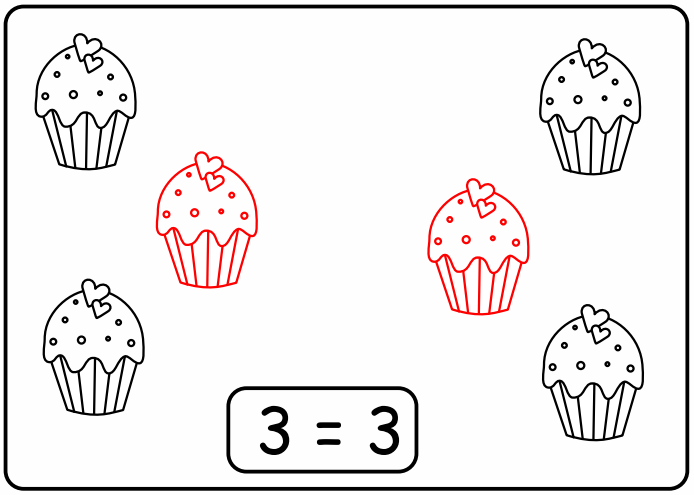

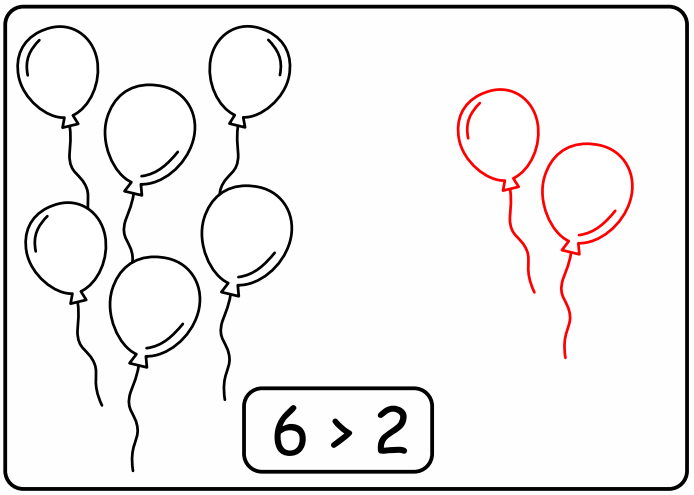

Dorysuj tyle rzeczy, aby każdy rysunek zgadzał się z podpisem.