ZEGAR - odpowiedzi -

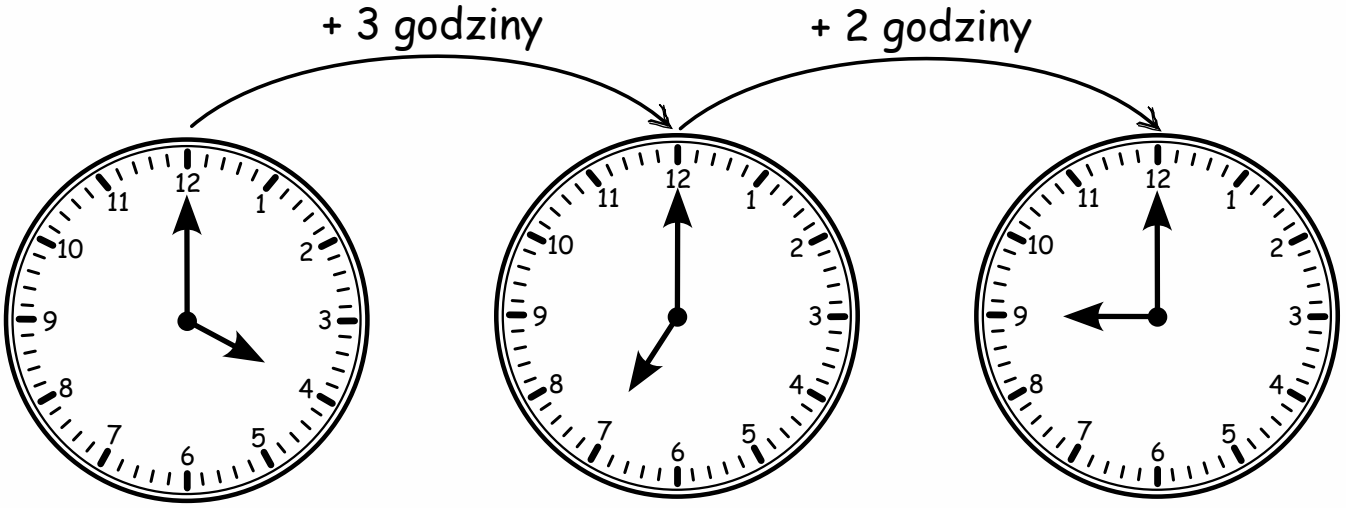

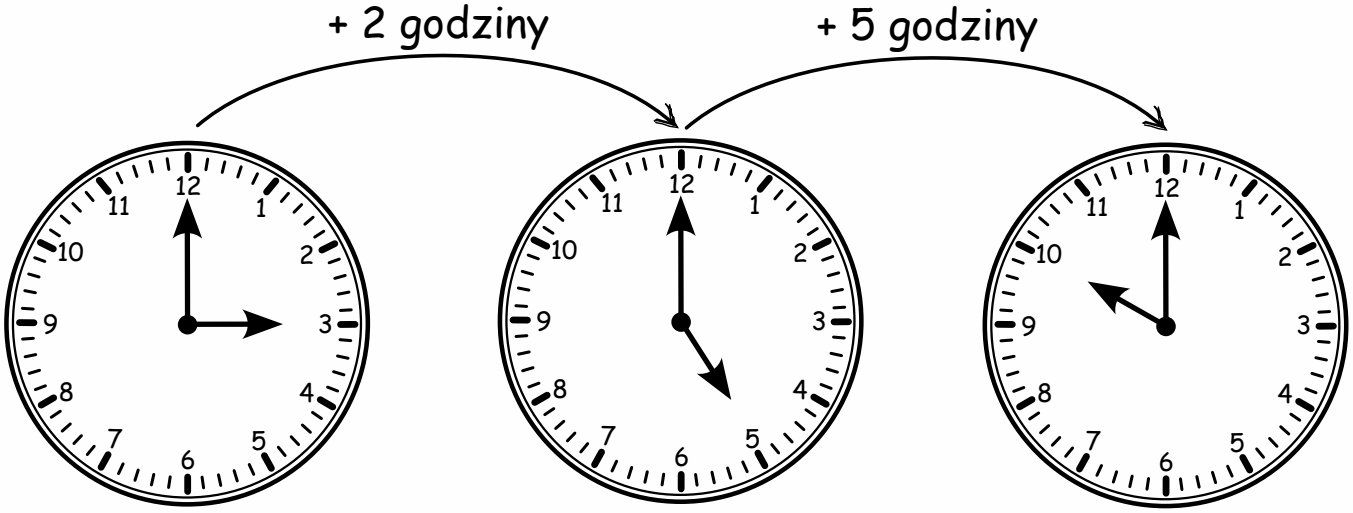

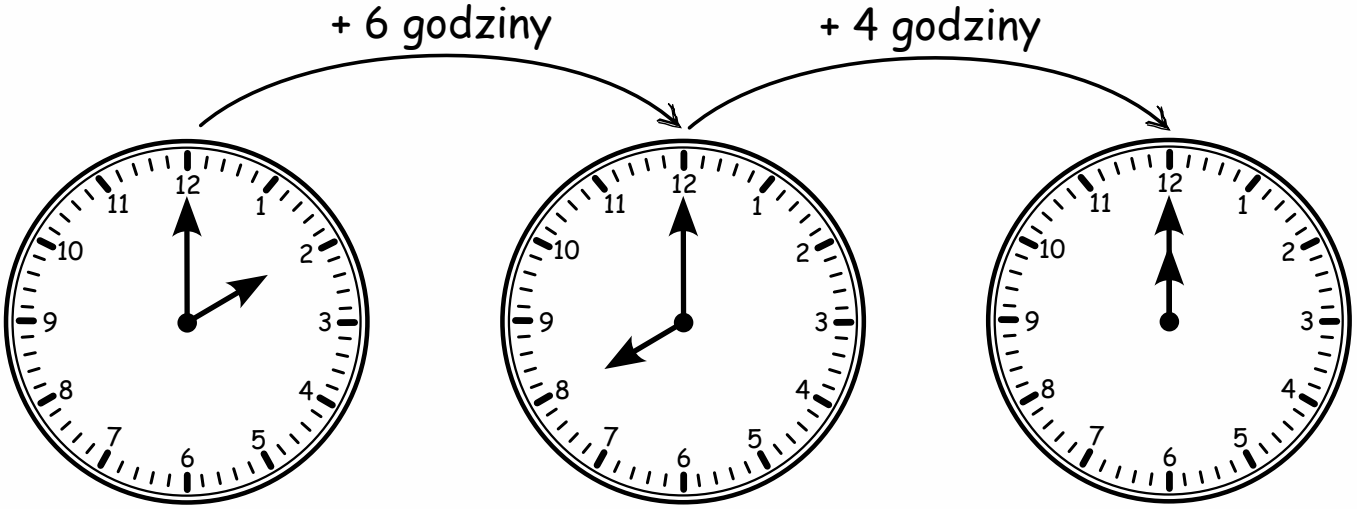

Dorysuj wskazówki na zegarach.

loveschool.pl