ZEGAR - odpowiedzi -

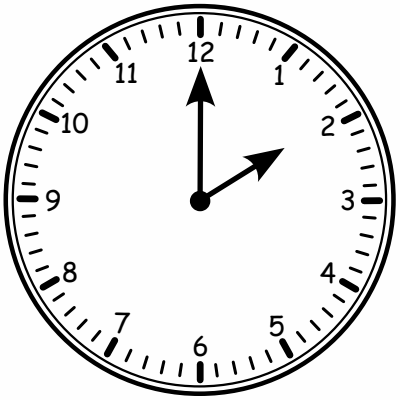

Dorysuj wskazówki na zegarach tak, aby wskazywały podane godziny.

14.00

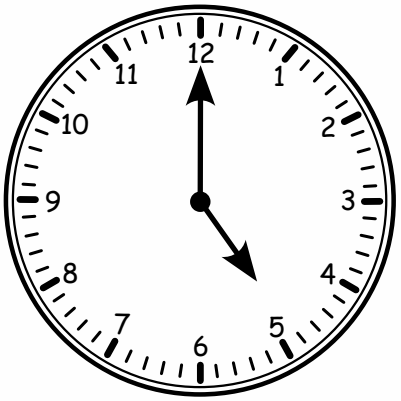

17.00

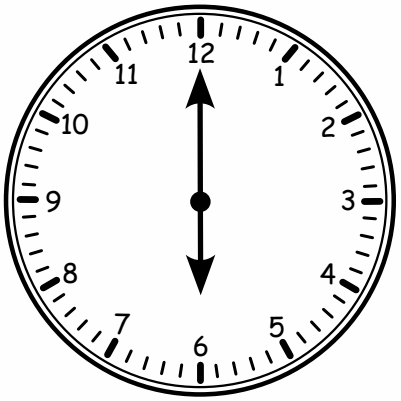

18.00

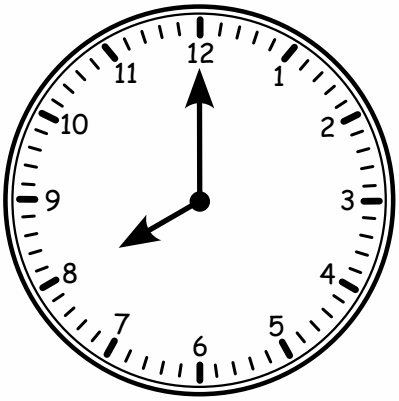

20.00

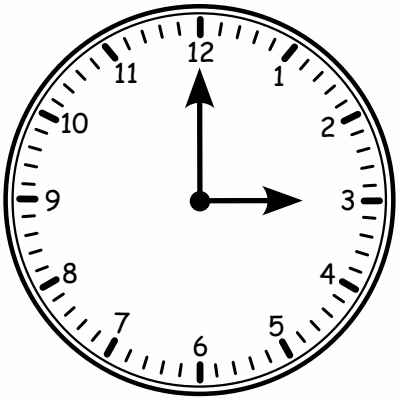

15.00

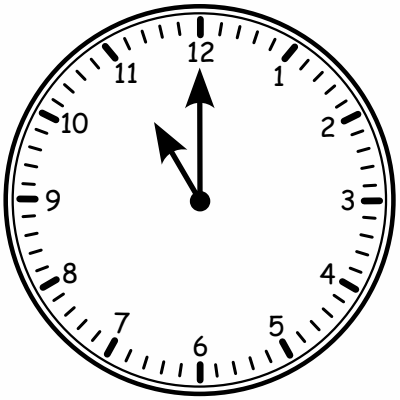

23.00

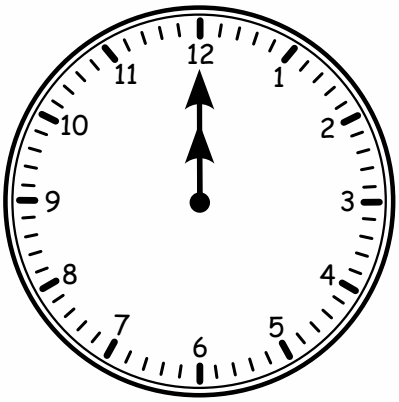

0.00

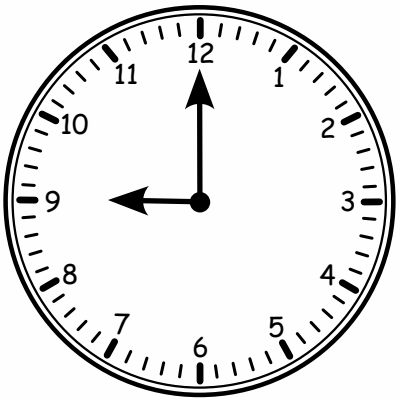

21.00

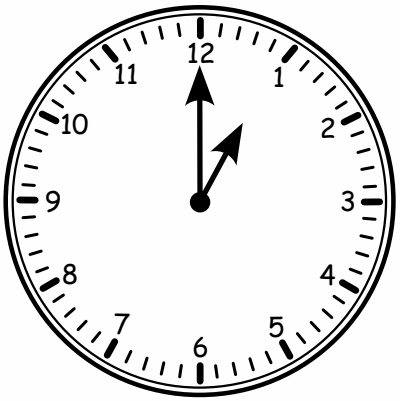

13.00