# ZEGAR - odpowiedzi -

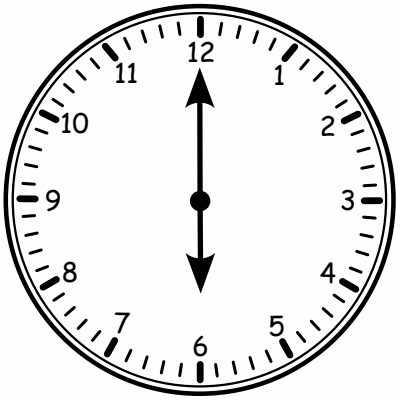

Dorysuj wskazówki na zegarach.

6.00

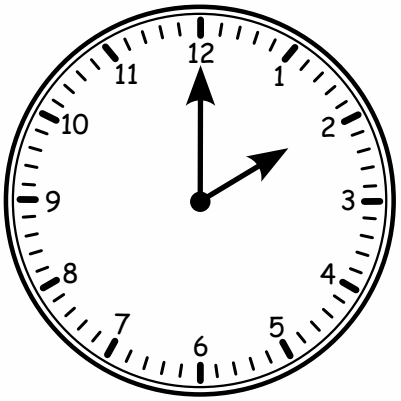

2.00

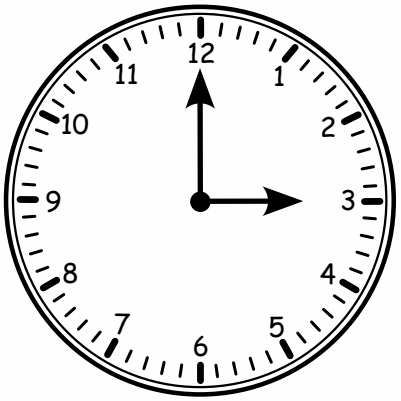

3.00

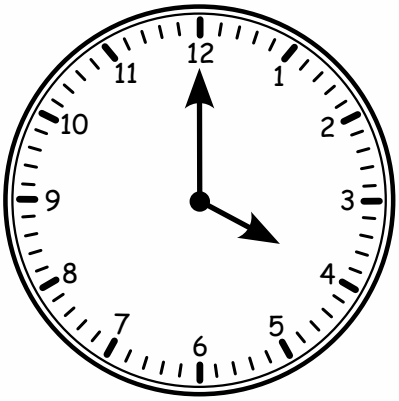

4.00

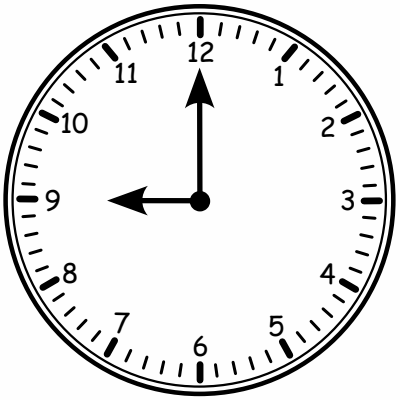

9.00

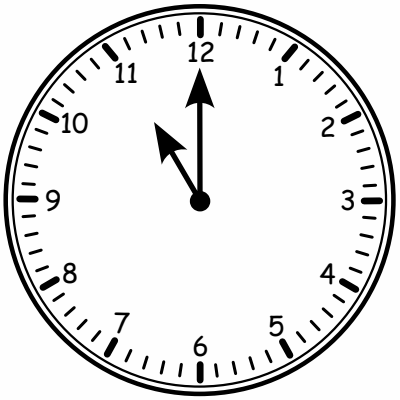

11.00

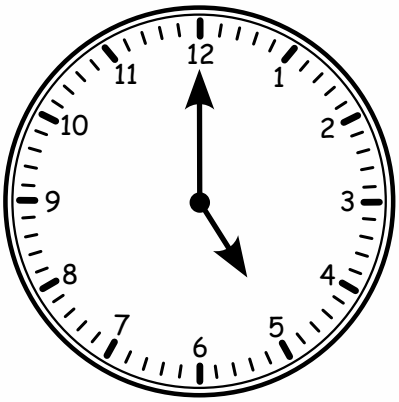

5.00

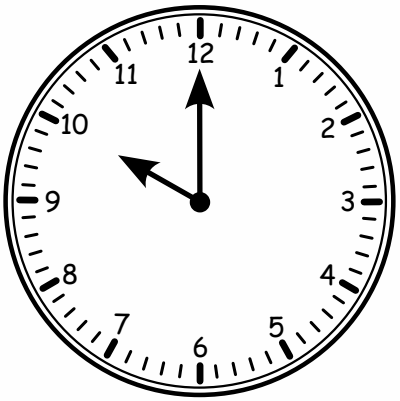

10.00

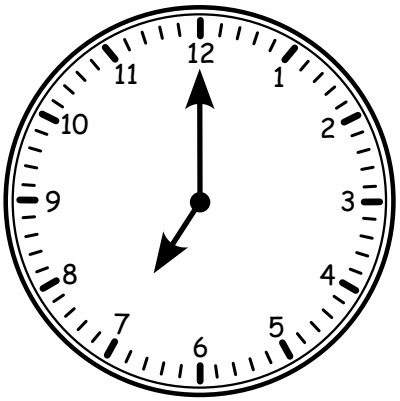

7.00

loveschool.pl