ZEGAR - odpowiedzi -

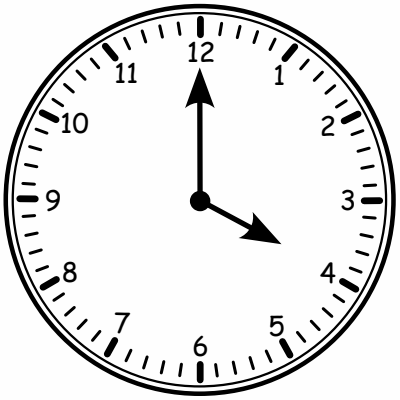

Napisz godziny, które wskazują zegary.

4.00

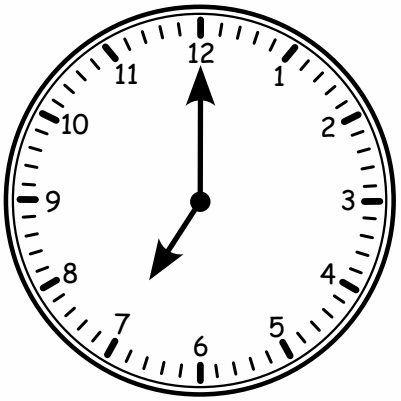

7.00

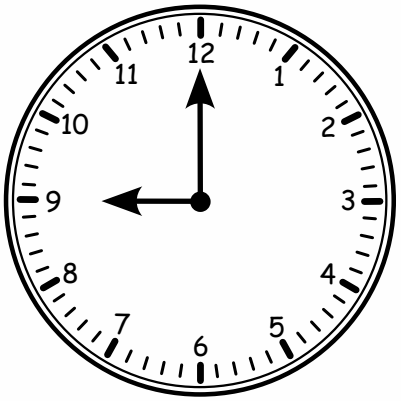

9.00

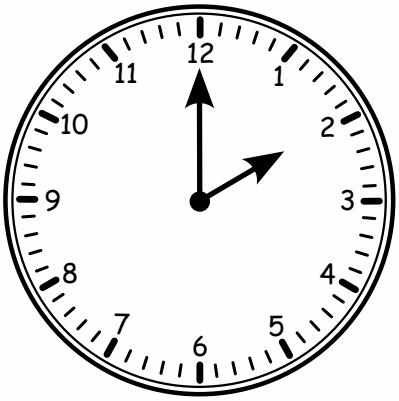

2.00

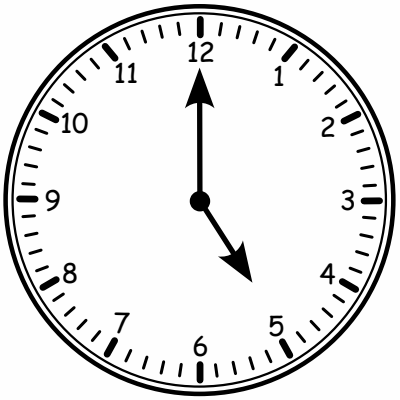

5.00

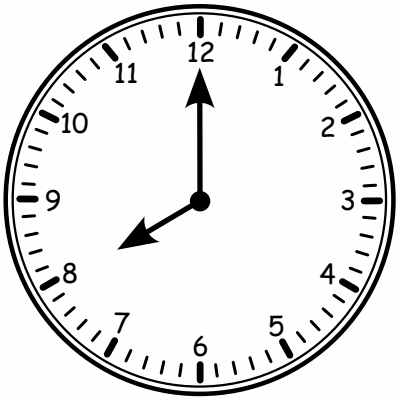

8.00

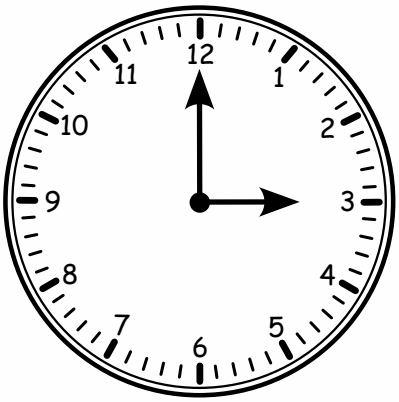

3.00

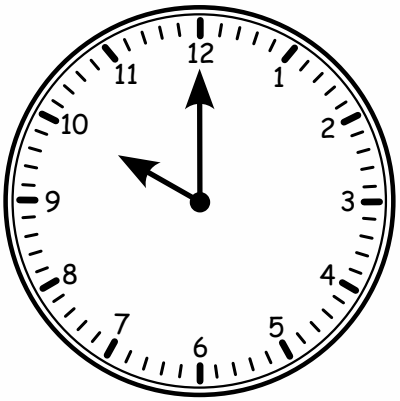

10.00

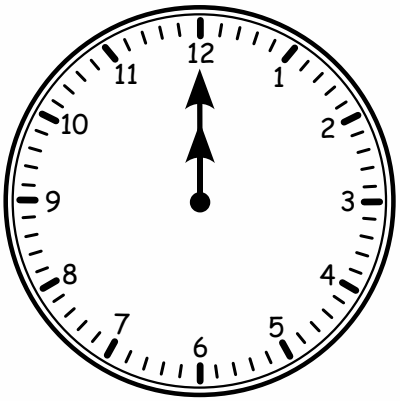

12.00

loveschool.pl