WAGA i WAŻENIE - zadanie -

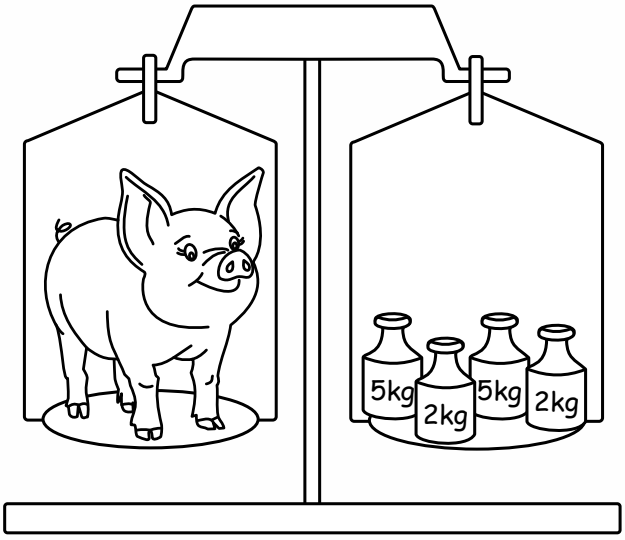

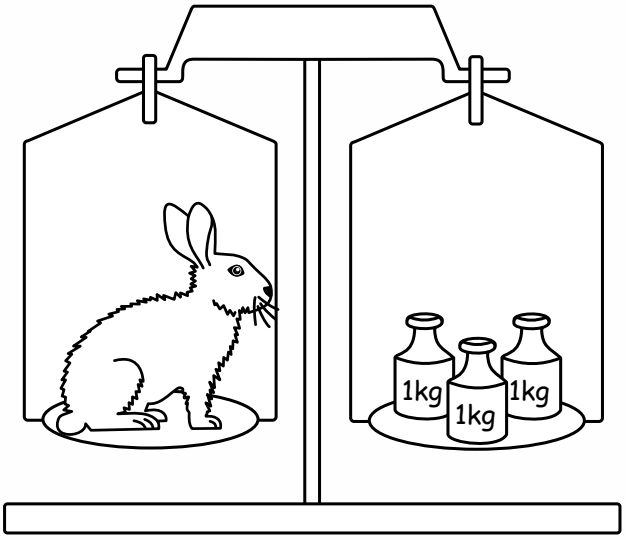

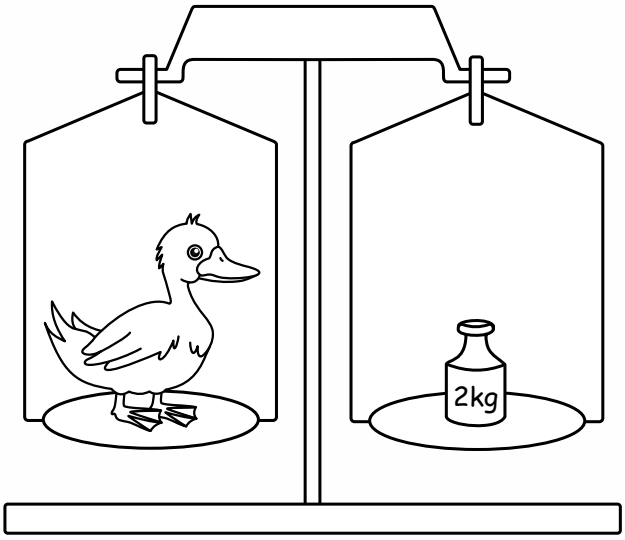

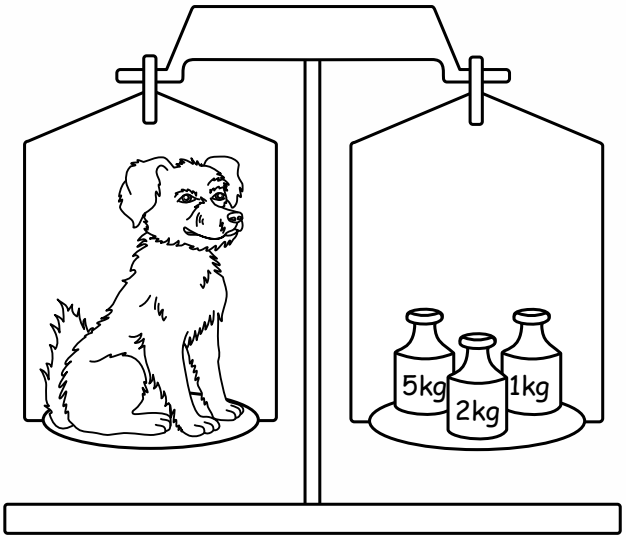

Przeanalizuj wagę zwierząt.

Zaznacz w kółko poprawną odpowiedź:

Najlżejsze zwierzę to:

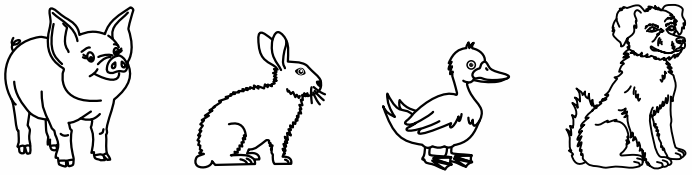

Najcięższe zwierzę to:

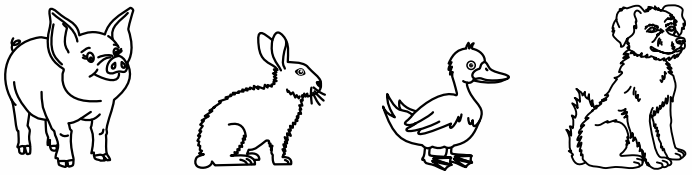

Zwierze o wadze 8kg to:

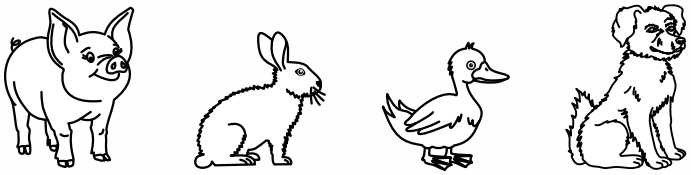